Geography

Topic – Globalisation The interconnectivity of the World - Coronavirus: Year of the ~~Rat~~ Bat

LO: to understand the causes and impacts of the coronavirus and how these have changed over time

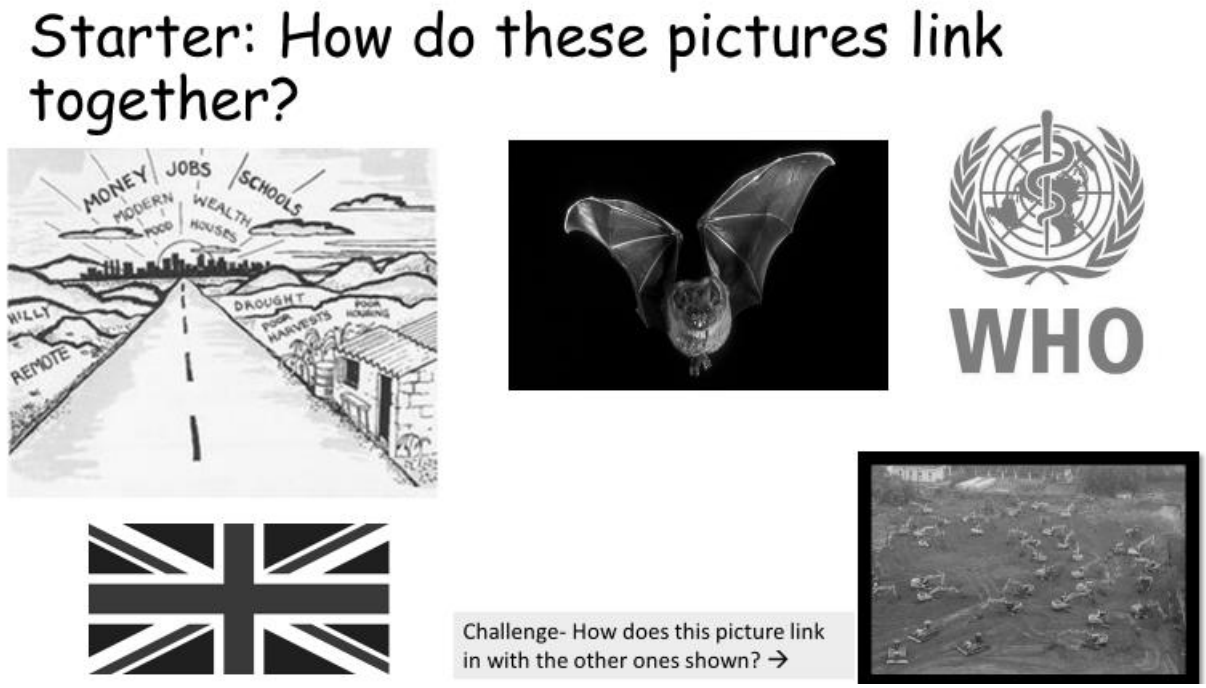

Figure 1: Image analysis

- **Task- Annotate the pictures to show how they link**

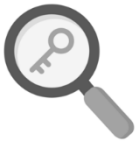

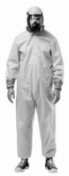

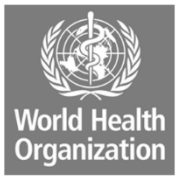

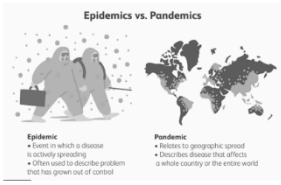

Task - Figure 2- Keyword Match-up

Key words Match

- **Virus-**
- **Pandemic-**
- **WHO-**
- **Quarantine-**

A disease/ virus that spreads worldwide

a period/ area people are placed in after being exposed to a virus.

a microscopic parasite which can infect living organisms and cause disease

Global organisation tasked with directing world health.

- **Task- Match the keyword with its definition**

Geography

Task - Figure 3- WHO gap fill

The WHO are the_____ _____ _____. Their primary role is to direct international health within the UN (United Nations) system and to lead partners in _____health responses. Established in_____, the WHO's head office is based in Geneva, Switzerland.

The _____ _____ are an intergovernmental organisation made up of _____ member states responsible for maintaining international _____and security.

1948, 193, Peace, United Nations, Global, World Health Organisation,

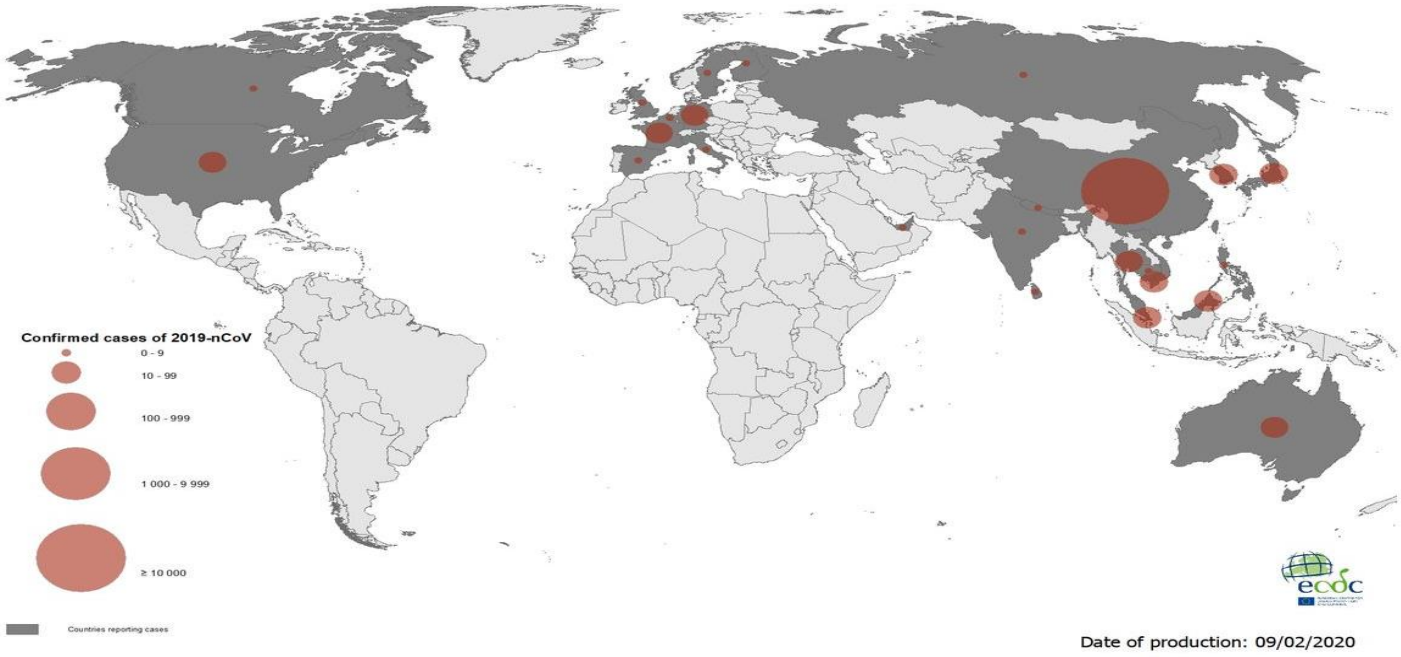

Task- Describe the distribution of the virus on the global scale in early 2020. Figure 4- Mapping the Coronavirus

- In February 2020, the virus was found mainly in……. however, I can see it was also found in…… the numbers infected were…….
- **Task answer or research the questions - Figure 5**

1. In which city did the virus begin?
2. What is the Viruses name?
3. Are the symptoms severe?
4. People over the age of _____ are most at risk
5. Who else is at risk?
6. How is the virus transmitted?
7. Does the coronavirus have a higher death rate compared to SARs and Ebola?

Geography

Figure 6- Impacts of the Coronavirus (Feb 2020)

Task - To decide whether the impact is **Social, Economic or Environmental - colour code the statements**

Task - EVALUATION- Pick one impact of the virus and justify why it is the most significant. Next, pick your least significant and explain why

910 deaths due to the virus, mainly elderly and sick. However, 3,466 people have recovered from the virus.	Global impact-28 countries effected including 4 people infected in the UK and 12 in the USA	40,628 worldwide cases- with 40,182 in China alone
Damage to tourism sector e.g. Western Australia- thousands of Chinese tourists have cancelled package holidays	The World Health Organization declared the outbreak "a public health emergency of international concern	Wuhan, a Chinese city of 11 million people, has been put under strict quarantine. Recently the entire region, spanning 56 million people has been quarantined.
Chinese Lunar holiday has been extended nationwide, leading to the temporary closures of schools, travel restrictions and a ban on public congregation	Economists have predicted China's estimated economic growth could fall 0.5 to 1.5 points from a projected 5.9 percent growth rate this year.	Travel, tourism and hospitality sectors have all been hit in China due to travel restrictions and international panic.
UK is advising a policy of 'only travel to China in emergency cases'	The virus could cost China $62 billion (CNN)	In Wuhan, one emergency hospital was created in 2 days and another is in progress and due for completion on the 5th of February
Fear and anxiety spreading faster than the virus.	Xenophobia due to the virus- many locations are reporting increased hate crimes toward Chinese people due to the outbreak.	The mortality rate from the new strain of the Coronavirus is believed to be low at 2% which is less than SARS at 10% and Ebola at 70%

That was the situation in early 2020. What about NOW?

The Virus has continued to spread and has had huge impacts on everyone's lives in the world.

- **Task- Using the below link - explain which countries have been most impacted.**

https://www.worldometers.info/coronavirus/#countries

Explain the geographical impacts of the virus – try and use UK examples if you can.

The countries that have been most impacted are…… data to show this includes……

- **Task - Write two to three sentences about each of the three points below**.

Try and back up your ideas with factual research - (Remember not all impacts are bad)

- Economical impacts- Jobs and the housing market

https://www.bbc.co.uk/news/business-51706225

- Social impacts - (People) Health and well being of different types of people, social activities e.g sports, weddings etc

https://www.un.org/development/desa/dspd/everyone-included-covid-19.html

- The Environment

https://www.nationalgeographic.co.uk/environment-and-conservation/2020/06/why-covid-19-will-end-up-harming-the-environment

What are the largest impacts of the virus and where has it hit hardest?

- ***The largest impacts of COVID 19 have been ……for example……this may be because…….***

- ***Further large impacts of COVID 19 have been on …… for example……this may be because…….***

- ***Other big impacts include ……for example……this may be because…….***